Area C CSEM Preliminary Exam

Friday, May 25, 2018

1. Provide short answers and *brief* explanations where needed for the following questions. No analysis is required. If you write more than a sentence or two, you are writing too much.

   (a) What is the right Cauchy-Green deformation/stain tensor? What does it express? List two of its properties.

   (b) How is the Green-St. Venant strain tensor related to the Cauchy-Green deformation/stain tensor?

   (c) It is proposed that the following represent models of physical phenomena. For each, state whether or not this is possible and why.

      i. $|\mathbf{v}| = \omega^{2/3} S^{1/2}$

      ii. $v_i = \sum_{j=1}^{3} Q_{ij} f_j$

      iii. $\mathbf{v} = \nabla \times \mathbf{g}$

      Here $\mathbf{v}$, is a velocity vector with Cartesian components v_i, $\mathbf{f}$ and $\mathbf{g}$ are vectors with components f_j and g_j, and Q_{ij} are components of a second rank tensor. Further, ω and S are angular frequency and slope, respectively.

   (d) What are constitutive relations, and why do we need them?

   (e) What physical principle is the following an expression of?

   $$\rho \frac{de}{dt} = T : D - \operatorname{div} \dot{q} + r$$

   What is the physical meaning of each term?

   (f) What is Ampère-Maxwell's law, and what does it express? Describe the physical meaning of the different terms in the law.

   (g) A particle with charge q is located at point $\mathbf{x}$ and is traveling with velocity $\mathbf{v}$ in an electric field $\mathbf{E}$ and magnetic field $\mathbf{B}$. What is the force on the particle?

   (h) Let h be Planck's constant and and p its momentum. What is the significance of

   $$p = \frac{h}{\lambda}$$

   Re-express p in terms of energy $E = h\nu$ and speed c, and again explain its significance.

   (i) A particle is in quantum state $\psi(\mathbf{x})$. Write an expression for the expected value of the kinetic energy of the particle.

   (j) Let L_i be the angular momentum in the x_i direction of the motion of a particle, and ψ be the wavefunction of the quantum state. If $L_3\psi = \hbar m \psi$ and $\phi = (L_1 + iL_2)\psi$, what is $L_3\phi$?

2. A cube of incompressible material of dimension a is subjected to a uniaxial load in the x_1 direction, resulting in a deformation that reduces the dimension in the x_1 direction to $\alpha^2 a$, with $0 < \alpha < 1$. The material has an incompressible neo-Hookean strain energy density function:

$$W(\mathbf{E}) = \mu I_{\mathbf{E}},$$

where $\mathbf{E}$ is the strain tensor, $I_{\mathbf{E}}$ is its first invariant and μ is the shear modulus.

   (a) Determine the deformation gradient tensor ($\mathbf{F}$), the right Cauchy-Green deformation tensor ($\mathbf{C}$) and the Green-St. Venant strain tensor ($\mathbf{E}$) in the material.

   (b) How much work was required to deform the material?

   (c) Because the material is incompressible, there is a degeneracy in the stress relation, so that the second Piola-Kirchhoff stress is given by

$$\mathbf{S} = \frac{\partial W}{\partial \mathbf{E}} + p\mathbf{F}^{-1}\mathbf{F}^{-T}$$

   where p can be determined from boundary conditions, in this case on the unloaded sides. Determine $\mathbf{S}$.

   (d) What is the total load force?

3. Consider a particle of mass m in a rectangular box $\Omega = [0, a] \times [0, b]$, where the potential $V = V(x, y)$ is given by:

$$V(x, y) = \begin{cases} 0 & \text{for } 0 \leq x \leq a, \quad 0 \leq y \leq b \\ \infty & \text{otherwise} \end{cases}$$

   (a) Write the Schrödinger equation (time independent) describing the motion of the particle

   (b) State any boundary conditions that the wavefunction must satisfy in this case

   (c) Derive the general solution of the wavefunction (Hint: separation of variables).

   (d) Derive the expression for the (discrete) energy spectrum.

   (e) For the special case of a square box ($a = b$), determine the energy E for the lowest and the next two higher energy levels.

4. Short problems – the best 4 out of 5 will count toward your grade:

(a)

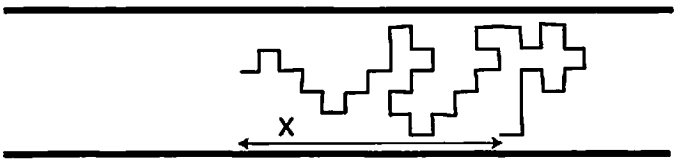

Consider a two-dimensional self-avoiding lattice random walk of N steps confined to an infinite 2D "tube". Let $\langle x^2 \rangle = \langle x^2 \rangle (N)$ be the mean square distance traveled in N steps and measured along the tube axis. How does $\langle x^2 \rangle$ scale with N in the limit $N \to \infty$?

(b) Same question as in (a), but for a non-self-avoiding random walk

(c) Does the 1D Ising model (with the interaction energy between neighboring spins being equal to J) exhibit a phase transition? If it does, what is the temperature T_c at which the transition happens?

(d) Write down the expression for the partition function of two identical particles obeying Fermi-Dirac statistics at temperature T. Each particle can be in two possible states, with energies ε_1 and ε_2.

(e) Explain (in no more than 3 sentences) what we mean when we say that the dynamics of some physical quantity, $x(t)$, is ergodic.

5.

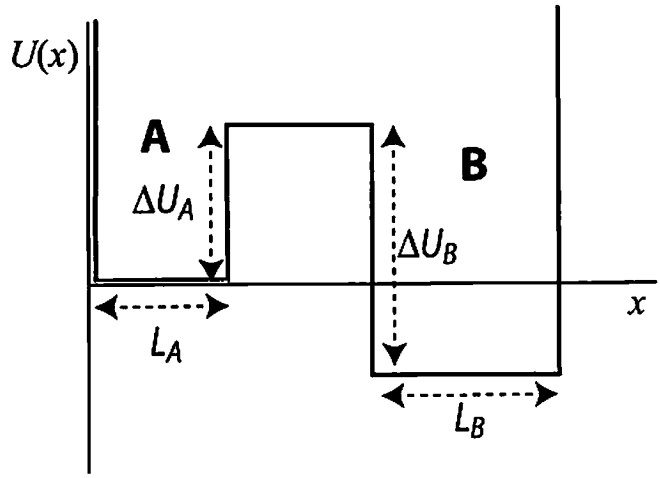

A one-dimensional particle is subjected to a double-well potential $U(x)$ (shown in the picture below), which consists of two square wells separated by a square barrier. The temperature of the particle's surroundings is T. Assume $\frac{\Delta U_A}{k_B T}, \frac{\Delta U_B}{k_B T} \gg 1$. The frictional force on the particle is proportional to its velocity and is given by $-\gamma \dot{x}$.

(a) Assuming overdamped dynamics, write down the Langevin and Smoluchowski equations describing the motion of the particle.

(b) State the fluctuation-dissipation theorem that relates the random noise term in the Langevin equation to the friction coefficient γ and to the temperature T.

(c) Estimate the equilibrium probability, w_A, of finding the system within the left potential well. Your answer should be given in terms of the quantities (potential energies and lengths) shown in the picture. (Note that the barrier height is assumed to be much higher than the thermal energy, so the probability to be in the barrier region between A and B can be neglected).

6.

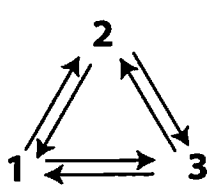

A 3-level system obeys stochastic dynamics described by the master equation:

$$\frac{dw_i}{dt} = -\sum_{j\neq i} k_{i\to j} w_i + \sum_{j\neq i} k_{j\to i} w_j \ ,$$

where w_i is the probability of occupying the state i, and $i, j = 1,2,3$.

(a) Assuming that all the coefficients $k_{i\to j}$ are known, what is the average time, $\langle t_2 \rangle$, that the system continuously spends in state 2 before jumping to a different state?

(b) Assuming $k_{1\to 2} = k_{2\to 3} = k_{3\to 1} = 1s^{-1}$ and $k_{2\to 1} = k_{3\to 2} = k_{1\to 3} = 0.01s^{-1}$, is the dynamics of the system time reversible? Recall that we called a stochastic process $i(t)$ (i being the system's discrete state) time reversible if the direct trajectory $i(t)$ and the time-reversed trajectory $i(-t)$ have the same statistical properties.

(c) Same question as (b) but for the following set of coefficients, $k_{1\to 2} = k_{2\to 3} = 1s^{-1}$, $k_{2\to 1} = k_{3\to 2} = 0.01s^{-1}$, $k_{3\to 1} = k_{1\to 3} = 0$.

Area C
May 2018

Solutions

4. Short problems – the best 4 out of 5 will count toward your grade:

(a) Consider a two-dimensional self-avoiding lattice random walk of N steps confined to an infinite 2D "tube". Let $\langle x^2 \rangle = \langle x^2 \rangle (N)$ be the mean square distance traveled in N steps and measured along the tube axis. How does $\langle x^2 \rangle$ scale with N in the limit $N \to \infty$?

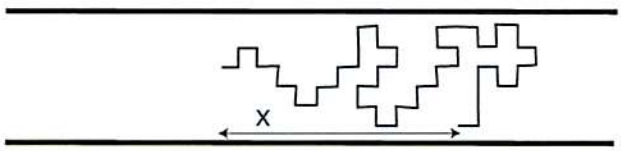

$\langle x^2 \rangle \propto N^2$

(b) Same question as in (a), but for a non-self-avoiding random walk $\langle x^2 \rangle \propto N$ [walks in x and y directions are decoupled]

(c) Does the 1D Ising model (with the interaction energy between neighboring spins being equal to J) exhibit a phase transition? If it does, what is the temperature T_c at which the transition happens?

$\boxed{\text{Yes}, \ T_c = 0}$

(d) Write down the expression for the partition function of two identical particles obeying Fermi-Dirac statistics at temperature T. Each particle can be in two possible states, with energies ε_1 and ε_2.

$Q = e^{-\beta(\epsilon_1 + \epsilon_2)}, \quad \beta = (k_B T)^{-1}$

(e) Explain (in no more than 3 sentences) what we mean when we say that the dynamics of some physical quantity, $x(t)$, is ergodic.

Time averages performed over a single long trajectory $x(t)$ are equal to ensemble averages

5. A one-dimensional particle is subjected to a double-well potential $U(x)$ (shown in the picture below), which consists of two square wells separated by a square barrier. The temperature of the particle's surroundings is T. Assume $\frac{\Delta U_A}{k_B T}, \frac{\Delta U_B}{k_B T} \gg 1$. The frictional force on the particle is proportional to its velocity and is given by $-\gamma \dot{x}$.

Area C
May 2018

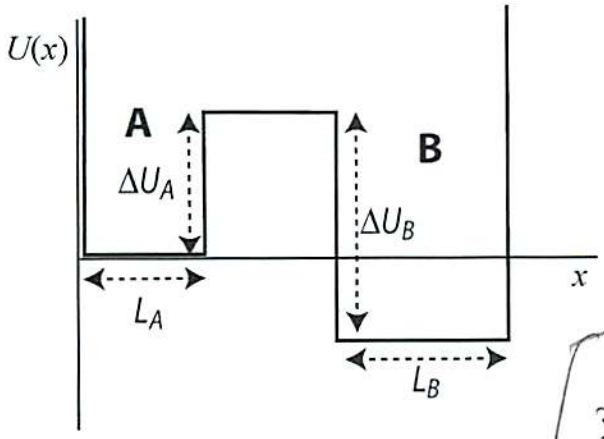

(a)

$$\gamma \dot{x} = -U'(x) + \eta(t)$$

$$\frac{\partial w}{\partial t} = D \frac{\partial}{\partial x}\left[\beta U'(x) + \frac{\partial}{\partial x}\right] w(x,t)$$

$$D = \frac{k_B T}{\gamma}$$

(a) Assuming overdamped dynamics, write down the Langevin and Smoluchowski equations describing the motion of the particle.

(b) State the fluctuation-dissipation theorem that relates the random noise term in the Langevin equation to the friction coefficient γ and to the temperature T. $\langle \eta(t)\eta(t')\rangle = 2\gamma k_B T\,\delta(t-t')$

(c) Estimate the equilibrium probability, w_A, of finding the system within the left potential well. Your answer should be given in terms of the quantities (potential energies and lengths) shown in the picture. (Note that the barrier height is assumed to be much higher than the thermal energy, so the probability to be in the barrier region between A and B can be neglected).

$$w_A = \frac{q_A}{q_A + q_B} \approx \frac{L_A e^{\beta \Delta U_A}}{L_A e^{\beta \Delta U_A} + L_B e^{\beta \Delta U_B}}$$

6.

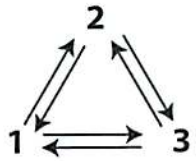

A 3-level system obeys stochastic dynamics described by the master equation:

$$\frac{dw_i}{dt} = -\sum_{j \neq i} k_{i \to j} w_i + \sum_{j \neq i} k_{j \to i} w_j \ ,$$

where w_i is the probability of occupying the state i, and $i, j = 1,2,3$.

Area C
May 2018

(a) Assuming that all the coefficients $k_{i\to j}$ are known, what is the average time, $\langle t_2 \rangle$, that the system continuously spends in state 2 before jumping to a different state?

$$\langle t_2 \rangle = \frac{1}{k_{2\to 1} + k_{2\to 3}}$$

(b) Assuming $k_{1\to 2} = k_{2\to 3} = k_{3\to 1} = 1s^{-1}$ and $k_{2\to 1} = k_{3\to 2} = k_{1\to 3} = 0.01s^{-1}$, is the dynamics of the system time reversible? Recall that we called a stochastic process $i(t)$ (i being the system's discrete state) time reversible if the direct trajectory $i(t)$ and the time-reversed trajectory $i(-t)$ have the same statistical properties.

(c) Same question as (b) but for the following set of coefficients, $k_{1\to 2} = k_{2\to 3} = 1s^{-1}$, $k_{2\to 1} = k_{3\to 2} = 0.01s^{-1}$, $k_{3\to 1} = k_{1\to 3} = 0$.

(b): Time-forward dynamics is mostly clockwise 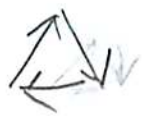 , so time reversed dynamics would be counterclockwise. <u>Not</u> time reversible.

(c) For any scheme like this

$$1 \rightleftarrows 2 \rightleftarrows 3$$

with nonzero rate coefficients the dynamics is time-reversible. To see this, note that the steady-state probabilities w_1, w_2, w_3 in this case always satisfy the detailed balance condition:

$$\frac{dw_1}{dt} = -k_{1\to 2} w_1 + k_{2\to 1} w_2 = 0$$

$$\boxed{k_{1\to 2} w_1 = k_{2\to 1} w_2 = 0}$$

Similarly, $\boxed{k_{2\to 3} w_2 = k_{3\to 2} w_3}$

CSEM Preliminary Exam – Area C

CSE 389C / CSE 389D
May 24, 2019

EXAM # ___

1. (30 points) Provide short answers and *brief* explanations where needed for the following questions. No analysis is required. If you write more than a couple of sentences, you are writing too much.

   (a) (2 pts) What is Cauchy's stress theorem? What principles does it rely on?

   (b) (4 pts) What is the difference between the Cauchy, first Piola-Kirchhoff and second Piola-Kirchhoff stress tenors. Why do we have these different stress tensors?

   (c) (4 pts) It is proposed that the following represent models of physical phenomena. For each, state whether or not this is possible and why.

      i. $c_{ij} = b_{ik}\, a_{kj}\, b_{ll}^{-1}$

      ii. $\mathbf{v} = \nabla \times \mathbf{g}$

      Here $\mathbf{v}$, is a velocity vector with Cartesian components v_i, $\mathbf{g}$ is a vector with components g_j, and a_{ij}, b_{ij}, c_{ij} are components of second rank tensors.

   (d) (2 pts) What is material frame indifference, and why is it important?

   (e) (4 pts) The Clausius-Duhem inequality (in the Lagrangian frame) is:

   $$\rho_0 \dot{\eta}_0 + \mathrm{Div}\frac{\mathbf{q_0}}{\theta} - \frac{r_0}{\theta} \geq 0$$

   What physical principle is it an expression of? What is the physical meaning of each term?

   (f) (4 pts) What physical principle is the following an expression of?

   $$\rho \frac{de}{dt} = T : D - \mathrm{div}\, \dot{q} + r$$

   What is the physical meaning of each term?

   (g) (4 pts) In the year 1900 three laws were in existence to describe the average energy per oscillator at temperature T and frequency ν of a back body:

   - Wien's law (with constants a, b):

   $$\hat{\epsilon} = a\,\nu\, \exp\left\{-b\,\frac{\nu}{T}\right\} \tag{1}$$

   - Rayleigh-Jeans' law:

   $$\hat{\epsilon} = \frac{1}{2} k_B\, T \tag{2}$$

   - Planck's law:

   $$\hat{\epsilon} = \frac{h\,\nu}{\exp\left(\frac{h\,\nu}{k_B T}\right) - 1} \tag{3}$$

   with h Planck's constant, k_B Boltzmann constant.

   How do they differ? What are their range of validity?

   (h) (2 pts) What is the photoelectric effect? How is it related to Planck's law?

   (i) (2 pts) What is the wave-particle duality? Write expressions in both angular frequency and wavenumber domain.

(j) (2 pts) Let L_i be the angular momentum in the x_i direction of the motion of a particle, and ψ be the wavefunction of the quantum state. If $L_3\psi = \hbar m\psi$ and $\phi = (L_1 + iL_2)\psi$, what is $L_3\phi$?

2. (40 pts) The incompressible Navier-Stokes equations for a fluid in a uniform gravitational field with acceleration vector g can be written in several different forms, two of them are:

$$\frac{\partial \mathbf{v}}{\partial t} + (\mathbf{v} \cdot \text{grad})\,\mathbf{v} = -\frac{1}{\rho}\text{grad}\,p + \nu\Delta\mathbf{v} + \mathbf{g} \tag{4}$$

$$\frac{\partial \mathbf{v}}{\partial t} - \mathbf{v} \times \boldsymbol{\omega} = -\frac{1}{\rho}\text{grad}\,p - \frac{1}{2}\text{grad}\,|\mathbf{v}|^2 + \nu\Delta\mathbf{v} + \mathbf{g} \tag{5}$$

where $\boldsymbol{\omega} = \text{curl}\,\mathbf{v}$ is the vorticity, ν is the kinematic viscosity and Δ is the Laplacian operator.

(a) (20 pts) Show that these two forms of incompressible Navier-Stokes are in fact equivalent (**Hint:** You might find this easiest in index notation).

(b) (20 pts) One way to write Bernoulli's equation (the most famous equation in fluid mechanics) is:

$$\mathbf{e} \cdot \text{grad}\left(p + \frac{1}{2}\rho|\mathbf{v}|^2 - \rho\mathbf{x} \cdot \mathbf{g}\right) = 0$$

where e is some unit vector. However, this is not true in general. There are several different sets of conditions under which Bernoulli's equation is true. Determine two such sets from the Navier-Stokes equations. You may use the equivalent forms of the Navier-Stokes equations listed above.

3. (30 pts) Consider a particle of mass m constrained to move in one dimension x, in a potential given by $V = m\omega^2x^2/2$.

(a) (5 pts) Write Schrödinger's equation for the particle.

(b) (5 pts) The ground-state wave function is given by

$$\psi(x) = ae^{-x^2/2\alpha^2}$$

where $\alpha^2 = \hbar/m\omega$. What is the ground state energy?

(c) (10 pts) In some quantum state, the wavefunction is given by:

$$\psi(x) \propto \begin{cases} (\beta - |x|)/\beta^2 & -\beta \le x \le \beta \\ 0 & \text{otherwise} \end{cases}$$

What are $\langle x \rangle$ and $\langle E \rangle$, the expected values of the position and energy of the particle.

(d) (10 pts) For the same quantum state as in (c), what is the probability that the particle will be observed with $x \ge \beta/2$?

4. (50 pts)

(a) (10 pts) A one-dimensional quantum particle on-a-ring is described by the Hamiltonian $\hat{H} = \frac{\hat{p}^2}{2I}, \hat{p} = \frac{\hbar}{i}\frac{\partial}{\partial\varphi}$, where φ is the angular coordinate of the particle. What are the stationary states $\psi_n(\varphi)$ (i.e. the solutions of the time-independent Schrödinger equation)?

(b) (10 pts) For a classical monoatomic gas consisting of atoms of mass m, at temperature T, write down the expression $P(v)$ describing the distribution of the absolute velocity of its atoms, $v = \sqrt{v_x^2 + v_y^2 + v_z^2}$.

(c) (10 pts) For a one-dimensional classical harmonic oscillator with the Hamiltonian $H = \frac{p^2}{2m} + \frac{m\omega^2 x^2}{2}$ at temperature T, write down the distributions $P(x)$ and $P(v)$ of its coordinate and velocity. What is the expectation value $\langle E \rangle$ of the oscillator's *total* energy?

(d) (10 pts) Write down the Langevin equation describing the motion of a one-dimensional free Brownian particle with coordinate x at temperature T. The friction force on the particle is proportional to its velocity, with a proportionality coefficient γ. State the fluctuation-dissipation theorem in this case. How is the friction coefficient γ related to the diffusion coefficient of the particle?

(e) (10 pts) For a non-self-avoiding random walk on a lattice, the probability of returning to the site from which the walk has originated scales with the number of steps N ($N \gg 1$) as $p(N) \propto N^{-\alpha}$. What are the values of α in one, two and three dimensions?

5. (25 pts)

Consider the one-dimensional Ising model with nearest neighbor interactions at zero magnetic field. The number of spins in the model is N ($N \gg 1$), and the interaction energy between neighboring spins is J ($J>0$).

(a) (10 pts) At temperature T, estimate the probability that exactly n spins are up and, correspondingly, $N-n$ spins are down. Assume that $n \ll N$.

(b) (5 pts) Make a qualitative sketch of the expectation value of a spin $\langle s \rangle$ as a function of temperature T (Note: do not use the mean-field approximation to answer this question).

(c) (5 pts) Assuming the mean field approximation for the 1D Ising model, how does the temperature T_c at which the order-disorder transition takes place depend on the parameters of the model?

(d) (5 pts) Is the mean-field theory a good approximation for the Ising model in 1D? In particular how does the mean-field value of T_c differ from its exact value?

6. (25 pts)

Consider an ideal gas of $N \gg 1$ indistinguishable, noninteracting particles obeying the Bose-Einstein statistics.

(a) (20 pts) Assuming that each particle can be in just two possible states with the energies ε_1 and ε_2 ($\varepsilon_2 > \varepsilon_1$), what is the expectation number of the number of particles n_2 found in the second state at temperature T?

(b) (5 pts) Answer the question of Part A assuming that the particles are distinguishable.

Area C CSEM Preliminary Exam

Monday, August 3, 2020

You may use your class materials (notes, textbook, old exams, cheat sheet, etc.) on this exam.

1. Provide short answers and *brief* explanations where needed for the following questions. No analysis is required. If you write more than a sentence or two, you are writing too much.

   (a) What is Cauchy's stress theorem? What principles does it rely on?

   (b) Why is tensor consistency an important constraint on mathematical models of physical systems

   (c) What is material frame indifference, and why is it important?

   (d) What physical phenomena give rise to the Cauchy stress term in the momentum equation, and why do we need a constitutive relation for this term?

   (e) What physical principle is the following an expression of?

   $$\rho_0 \dot{\eta}_0 + \mathrm{Div}\, \frac{\mathbf{q_0}}{\theta} - \frac{r_0}{\theta} \geq 0$$

   What is the physical meaning of each term?

   (f) What physical phenomenon is expressed in the following equation:

   $$\nabla \times \mathbf{E} = -\frac{\partial \mathbf{B}}{\partial t}$$

   and what is a common device that relies on this phenomenon?

   (g) A particle with charge q is located at point $\mathbf{x}$ and is traveling with velocity $\mathbf{v}$ in an electric field $\mathbf{E}$ and magnetic field $\mathbf{B}$. What is the force on the particle?

   (h) In quantum mechanics what observable is represented by the operator $-i\hbar\nabla$

   (i) A particle is in quantum state $\psi(\mathbf{x})$. Write an expression for the expected value of the position of the particle.

   (j) In a quantum system with wavefunction ψ, you have precise knowledge of an observable Q. What does this tell you about ψ?

Solve only two of the following three problems

2.

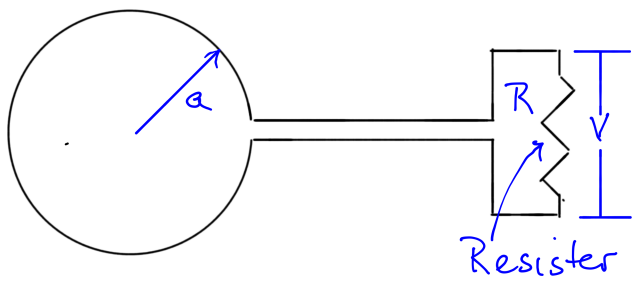

A cube of incompressible material of dimension a is subjected to a shear load on the faces normal to the x_1 direction, resulting in a deformation that displaces these faces relative to each other in the direction normal to one of the other faces (call it the x_2 direction) by an amount αa. The material has an incompressible neo-Hookean strain energy density function:

   $$W(\mathbf{E}) = \mu I_{\mathbf{E}},$$

   where $\mathbf{E}$ is the strain tensor, $I_{\mathbf{E}}$ is its first invariant and μ is the shear modulous.

(a) Determine the deformation gradient tensor ($\mathbf{F}$), the right Cauchy-Green deformation tensor ($\mathbf{C}$) and the Green-St. Venant strain tensor ($\mathbf{E}$) in the material.

(b) How much work was required to deform the material?

(c) Because the material is incompressible, there is a degeneracy in the stress relation, so that the second Piola-Kirchhoff stress is given by

$$\mathbf{S} = \frac{\partial W}{\partial \mathbf{E}} + p\mathbf{F}^{-1}\mathbf{F}^{-T}$$

where p can be determined from boundary conditions, in this case on the unloaded sides. Determine $\mathbf{S}$.

(d) What is the total load force.

3. You are interested in measuring the time varying magnetic field $\mathbf{B}(\mathbf{x}, t)$ at a point $\mathbf{x}$. It is proposed that a planar circular loop of wire of radius a be used as a probe. We will use Farady's law to analyze how that might work.

(a) Let $\mathbf{n}$ be a unit normal to the plane of the wire loop and assume that a is small enough that variations in $\mathbf{B}$ over the interior of the loop are negligible. If the center of the loop is placed at the point $\mathbf{x}$, what is the energy per unit charge gained/lost when the charge moves around the loop once? Does it matter how fast the charge is moving?

(b) A real wire has resistance R, so that energy is dissipated at the rate I^2R when a current I flows through it. If the wire loop has resistance R_l, what is the current flowing through the wire so that the energy imparted to the charges balances the dissipation?

(c) If an electrical resister with resistance $R \gg R_l$ is placed in the wire loop circuit as shown in the figure, then the effective resistance of the loop is R (Note: the wires going from the loop to the resister are so close together that the net effect of the magnetic field on them is negligible). The voltage difference between the two sides of a resister is $V = IR$. What is V for the resister in the figure, if the loop is placed as in (a)?

(d) If one measures V, what can one infer about the magnetic field?

4. Consider a particle of mass m constrained to move only along the x axis in a potential given by:

$$V(x) = \begin{cases} 0 & 0 \leq x \leq a \\ \infty & \text{otherwise} \end{cases}$$

(a) Write the Schrödinger equation (time independent) describing the motion of the particle, stating any boundary conditions the wavefunction must satisfy

(b) Determine the energy levels and associated wave functions.

(c) Let $\tilde{Q}$ be the operator

$$\tilde{Q}\psi = \frac{d^2\psi}{dx^2} \qquad 0 \leq x \leq a.$$

Is the associated quantity Q an observable? Why or why not? If so what is the physical observable?

(d) What is the expected value of the kinetic energy of the particle if its wavefunction is given by $a\psi_n + b\psi_m$, where $a^2 + b^2 = 1$ and ψ_i is the wavefunction associated with ith energy level?

You are required to solve <u>one and only one</u> of the following two problems

5. We consider the Kepler problem for two bodies of masses m_1 and m_2 and positions $\mathbf{r}_1$ and $\mathbf{r}_2$, respectively. The masses interact via the gravitational attraction, with a gravitational constant $G = 6.67 \cdot 10^{-11}$ m^{3}kg^{-1}s^{-2}.

(a) Write the potential energy of this system of masses in terms of m_1, m_2, $\mathbf{r}_1$, $\mathbf{r}_2$, and G. [1]

(b) Write the Lagrangian for this problem. [1]

(c) Let us call $\mathbf{R}$ the position of the center of mass of this system, and $\mathbf{r}$ the position of m_2 relative to m_1. Perform a coordinate transformation in order to write the Langrangian from (b) in the center-of-mass reference frame. The expression for the center-of-mass coordinates is known from the lecture notes. [3]

(d) Check that each term in the Lagrangian obtained in (c) has the correct dimensions of an energy. [1]

(e) The total angular momentum of this system is $\mathbf{L} = \mathbf{r} \times \mu\dot{\mathbf{r}}$, where $\mu = m_1 m_2/(m_1+m_2)$ denotes the reduced mass. Using the Euler-Lagrange equation, show that $\mathbf{L}$ is a constant of motion. [3]

(f) Show that the trajectory $\mathbf{r} = \mathbf{r}(t)$ lies in a plane passing through the origin of the reference frame and perpendicular to $\mathbf{L}$. [2]

(g) We orient the Cartesian axes of the center-of-mass reference frame so that the z axis points along the direction of the total angular momentum $\mathbf{L}$. Determine the Lagrangian of the system in the two-dimensional polar coordinates r and θ, having defined: [3]

$$x = r\cos(\theta), \qquad y = r\sin(\theta).$$

(h) Determine the canonical momenta p and p_θ conjugated to the coordinates r and θ, respectively. [4]

(i) Using the results of (h) and the Legendre transform, show that the Hamiltonian of this system can be written as: [3]

$$H = \frac{p^2}{2\mu} + \frac{p_\theta^2}{2\mu r^2} - \frac{k}{r} \ .$$

(j) Using Hamilton's equations, prove that the canonical momentum p_θ is a constant of motion. [1]

(k) Sketch the effective potential energy $p_\theta^2/2\mu r^2 - Gm_1m_2/r$, and explain the physical meaning of each term. [2]

(l) Discuss qualitatively the nature of the trajectory $[r(t), \theta(t)]$ for the case when the total kinetic and potential energy of the system corresponds exactly to the bottom of the potential well sketched in (k). Determine the radius of this trajectory. [3]

(m) Using the radius determined in (l), calculate the average Moon's distance from Earth. The masses of Earth and Moon are $m_{\rm E} = 5.97 \cdot 10^{24}$ kg and $m_{\rm M} = 7.34 \cdot 10^{22}$ kg, respectively. [3]

6. A possible realization of a quantum computer consists of a semiconductor with an ordered array of impurities, where each impurity atom carries an electron spin that serves as a quantum bit of information. The spins are oriented parallel (↑) or antiparallel (↓) to the z direction of a Cartesian reference frame, and interact with an external magnetic field whose component along the z direction is B. We model each of these spins using a two-level quantum system with energies $E_\uparrow = -e\hbar B/m$ and $E_\downarrow = e\hbar B/m$. Here e and m denote the charge and mass of an electron, respectively, and $\hbar$ is the reduced Planck constant. There is no interaction between spins.

(a) Write the canonical partition function Z of this system as a function of the temperature T. [2]

(b) Using the definition of canonical partition function, show that the thermodynamic average of the energy of each spin at equilibrium is:

$$\langle E \rangle = -\frac{\partial}{\partial \beta} \log Z, \qquad \beta = \frac{1}{k_{\rm B} T} \ ,$$

where T is the absolute temperature and $k_{\rm B}$ is Boltzmann's constant. [3]

(c) Starting from the definition of Gibbs' entropy, express the entropy associated with each spin in terms of the partition function Z and the temperature T. [4]

(d) Combine the results of (a) and (b) to obtain the Helmoltz free energy of each spin at equilibrium. [3]

(e) It can be shown that the thermodynamic average of the magnetization per spin can be obtained from the Helmoltz free energy via:

$$\langle M \rangle = -\frac{\partial F}{\partial B} \ .$$

Using this relation, express the average magnetization of the system in terms of e, $\hbar$, m, B, and $k_{\rm B}T$. [5]

(f) Sketch the dependence of the average magnetization obtained in (c) on the magnetic field B, at fixed temperature. Indicates the scales in your plot. [3]

(g) Describe the spin configuration of the system in the limit $|B| \gg mk_{\mathrm{B}}T/e\hbar$. [1]

(h) Sketch the dependence of the average magnetization obtained in (c) on the temperature T, at fixed magnetic field $B > 0$. Indicates the scales in your plot. [3]

(i) Describe the spin configuration of the system in the limit $T \gg e\hbar|B|/mk_{\mathrm{B}}$. [1]

(j) The Curie-Weiss model discussed in the lecture notes exhibits a paramagnetic-ferromagnetic phase transition at a critical temperature. Provide a tentative explanation for why, unlike the Curie-Weiss model, the system studied here does not exhibit a phase transition. [3]

(k) Calculate the magnetic field B required to achieve 99% of the maximum possible magnetization at room temperature (300 K). [2]

CSEM Area C Preliminary Exam
The University of Texas at Austin
Monday, May 24, 2021

The exam consists of three parts, Part A (short questions), Part B (long questions about topics covered during the first semester), and Part C (long questions about topics covered during the second semester).

You are required to answer all the short questions in Part A; one question in Part B; and one question in Part C. The total numbers of points is 10 (Part A) + 30 (Part B) + 30 (Part C).

You can use your lecture notes. The deadline for submission is 3PM CST.

Part A: Answer all of the following ten short questions

1. (10pts total) Provide short answers and *brief* explanations where needed. No analysis is required.

   (a) (1 pt) What is the Cauchy hypothesis in continuum mechanics, and why do we need it?

   (b) (1 pt) What are the physical principles expressed in the following relations and what is the physical meaning of each term?

   $$\dot{\rho} = -\rho I : D$$

   (c) (1 pt) Let F be the deformation gradient tensor. What is the kinematical interpretation of the following relationship:

   $$\frac{d}{dt}(\det\, F) = (\det\, F)\,\mathrm{tr}(F^{-1}\,\dot{F})$$

   (d) (1 pt) What is material frame indifference, and why is it important?

   (e) (1 pt) What is the difference between the Cauchy, first Piola-Kirchhoff and second Piola-Kirchhoff stress tenors. Why do we have these different stress tensors?

   (f) (1 pt) State the canonical quantization conditions for the position and momentum of a particle.

   (g) (1 pt) Sketch the bonding and antibonding wavefunctions of an electron in the H_2^+ molecular cation .

   (h) (1 pt) State the symmetry of fermionic and of bosonic wavefunctions under particle exchange.

   (i) (1 pt) Explain why we can think of light as a collection of discrete energy quanta called photons.

   (j) (1 pt) Explain how the notion of temperature arises in the context of statistical mechanics.

Part B: Answer one and only one of the following two questions (q. 2 or q. 3)

2. Consider a body undergoing arbitrary rigid motions

$$\boldsymbol{\varphi}(\boldsymbol{\xi}, t) \;=\; \boldsymbol{\Lambda}(t)\,\boldsymbol{\xi} \;+\; \boldsymbol{c}(t)$$

where $\boldsymbol{\varphi}$ are points in the reference configuration, $\boldsymbol{\Lambda}(t)$ is a time-varying rotation, and $\boldsymbol{c}(t)$ is a time-varying vector.

(a) (6 pts) Show that the following relationship holds between the 1st Piola-Kirchhoff tensor $\boldsymbol{P}$ and the 2nd Piola-Kirchhoff tensor $\boldsymbol{\Sigma}$:

$$\boldsymbol{P} : \dot{\boldsymbol{F}} \;=\; \frac{1}{2}\boldsymbol{\Sigma} : \dot{\boldsymbol{C}}$$

with deformation gradient $\boldsymbol{F}$ and right Cauchy strain tensor $\boldsymbol{C}$.

(b) (6 pts) Show that $\boldsymbol{P} : \dot{\boldsymbol{F}}$ vanishes for arbitrary rigid motions.

(c) (6 pts) Let the internal energy density e and heat flux $\boldsymbol{q}$ fields be given by constitutive relations of the form:

$$\begin{aligned} e &= \alpha\,\theta \\ \boldsymbol{q} &= -\kappa\,\nabla\theta \end{aligned}$$

where α and κ are scalar constants, and θ is absolute temperature. Show that the conservation equation for energy reduces to

$$\rho_0\,\alpha\,\frac{\partial\theta}{\partial t} \;=\; \kappa\,\Delta\,\theta \;+\; r_0$$

with ρ_0 and r_0 density and heat supply in the reference configuration, and differential operators ∇ and Δ taken with respect to reference configuration space, $\boldsymbol{\xi}$.

(d) (6 pts) Suppose the constitutive relation for e is replaced by a constitutive relation for the Helmholtz free energy ψ and entropy η of the form

$$\begin{aligned} \psi &= \hat{\psi}(\theta) \\ \eta &= -\frac{d\hat{\psi}(\theta)}{d\theta} \end{aligned}$$

for a given function $\hat{\psi}$. Then, re-derive the conservation equation of energy in terms of $\hat{\psi}(\theta)$ and θ.

(e) (6 pts) Assuming a constitutive relation as in part (d), determine for which parameter range of κ the Clausius-Duhem inequality is satisfied for arbitrary rigid body motions and temperature fields. What is the implication (i.e., physical meaning) for those parameters, for which the inequality is *not* satisfied?

3. (30 points) In a linearly elastic solid undergoing small (infinitesimal) deformations the second Piola-Kirchhoff stress tensor $\mathbf{\Sigma}$ is given by

$$\mathbf{\Sigma} = \lambda \nabla \cdot \mathbf{u}\,\mathbf{I} + \mu\,(\nabla \mathbf{u} + \nabla \mathbf{u}^T)$$

where $\mathbf{u}$ is the small displacement, $\mathbf{I}$ is the identity tensor and λ and μ are constants.

(a) (6 pts) Assuming no body forces and starting with conservation of momentum, derive an equation for the evolution of $\mathbf{u}$.

(b) (6 pts) Show that these equations admit two classes of wave solution, one in which the displacements are in the direction of wave propagation, and one in which the displacements are orthogonal to the direction of propagation.

(c) (6 pts) Determine the velocities of these waves.

(d) (6 pts) Determine the spin tensor W for this problem.

(e) (6 pts) What are the implications of these solutions on the shaking you would feel during an earthquake?

Part C: Answer one and only one of the following two questions (q. 4 or q. 5)

4. (30 points) We consider the time-independent Schrödinger equation for an electron in the hydrogen atom:

$$-\frac{\hbar^2}{2m}\nabla^2\psi - \frac{e^2}{4\pi\varepsilon_0 r}\psi = E\,\psi\,, \tag{1}$$

where m and e are the electron mass and charge, respectively, $\hbar$ is the Planck constant and ε_0 is the dielectric permittivity of vacuum. The proton is located at the origin of the reference frame. r indicates the distance between the electron and the proton.

(a) (6pts) Let r, θ, and ϕ indicate the electron position in spherical coordinates. Consider the function defined by $\psi(r,\theta,\phi) = r^{-1}u(r)Y_{lm}(\theta,\phi)$, where Y_{lm} denotes a spherical harmonic. Show that, after replacing this expression in Eq. (1), one obtains the following equation for $u(r)$:

$$-\frac{\hbar^2}{2m}\frac{d^2u}{dr^2} + \frac{\hbar^2}{2m}\frac{l(l+1)}{r^2}\,u - \frac{e^2}{4\pi\varepsilon_0 r}\,u = E\,u \tag{2}$$

Indicate the intermediate steps in your derivation.

(b) (4pts) Determine the normalization condition that the function u must fulfil for the wavefunction ψ to be correctly normalized.

(d) (4pts) Consider the function

$$u(r) = A\,r\exp(-\lambda r)$$

where A and λ are real-valued positive constants. Express A in terms of λ by requiring that the wavefunction ψ given in (a) be normalized.

(e) (6pts) After setting $l = 0$ in Eq. (2), show that the expectation value of the electron energy on the normalized wavefunction determined in (a), as a function of the parameter λ, is given by:

$$\langle E\rangle_\lambda = \frac{\hbar^2}{2m}\lambda^2 - \frac{e^2}{4\pi\varepsilon_0}\lambda$$

(f) (4pts) Determine the minimum of the expectation value $\langle E\rangle_\lambda$ with respect to the parameter λ, and express your result in terms of the Hartree energy.

(g) (3pts) Provide a physical interpretation for the energy minimum $\langle E\rangle_\lambda$ determined in (f) and for the corresponding parameter λ.

(h) (3pts) Antihydrogen is the antimatter counterpart of hydrogen. It consists of an antielectron, a particle with the same mass of an electron but positive charge $+e$, and an antiproton, a particle with the same mass of a proton but negative charge $-e$. This atom of antimatter can be produced in particle accelerators. Find the energy of the ground state of the antielectron in the antihydrogen atom.

5. (30 points) We describe the vibrations of a silicon crystal as a set of N independent quantum harmonic oscillators, all with the same oscillation frequency ω. We want to investigate the statistical properties of this system within the canonical ensamble.

   (a) (4pts) Let us assume that the first oscillator is in the n_1-th quantum state, with n_1 being a non-negative integer, the second oscillator is in the quantum state n_2, and so on. Write the total energy of this system as a function of $n_1, n_2, \cdots, n_N$ and ω.

   (b) (6pts) Derive the canonical partition function Z for this system, and express your result as a function of ω, temperature T, and number of oscillators N.

   (c) (5pts) The canonical average of the number of phonons in each oscillator at the absolute temperature T can be evaluated as:

$$\langle n \rangle = -\frac{1}{2} - \frac{k_{\mathrm{B}} T}{N\hbar} \frac{\partial \log Z}{\partial \omega},$$

   where $\hbar$ and k_{B} are the Planck and Boltzmann constants, respectively. Using this expression together with the results of (a) and (b), show that the average number of phonons $\langle n \rangle$ in each oscillator coincides with the Bose-Einstein distribution:

$$n(\omega, T) = \left[\exp\left(\frac{\hbar\omega}{k_{\mathrm{B}} T} \right) - 1 \right]^{-1}.$$

   (d) (5pts) Let us call $\mathbf{u}$ the vector corresponding to the displacement of a given atom in the above crystal from its equilibrium site. Write an expression for the mean-square displacement $\langle |\mathbf{u}|^2 \rangle$ at the temperature T, as a function of the frequency ω and the mass M of a silicon atom (Hint: This question does not require derivations, and the use of the lecture notes is allowed).

   (e) (4pts) The mass of a silicon atom is $M = 4.66 \cdot 10^{-26}$ kg, and the oscillation frequency is $\omega = 14$ THz. Calculate the average root mean-square displacement, $\sqrt{\langle |\mathbf{u}|^2 \rangle}$, of a silicon atom at room temperature ($T = 300$ K). Compare your result with the equilibrium distance between nearest-neighbor atoms in the silicon crystal, $0.235 \cdot 10^{-9}$ m.

   (f) (6pts) In order to determine the melting point of a crystal, we can assume that the solid/liquid phase transition occurs when the root-mean-square displacement of the atoms in the solid reaches 50% of the interatomic distance at equilibrium. Using the interatomic distance distance given in (e), determine the melting temperature of the silicon crystal, and compare your estimate with the measured melting point 1683 K.

CSEM Area C Preliminary Exam
The University of Texas at Austin
May 25, 2022

The exam consists of three parts, Part A (short questions), Part B (long questions on topics covered during the first semester), and Part C (long questions on topics covered during the second semester).

You are required to answer all the short questions in Part A, one question in Part B, and one question in Part C. The total numbers of points is 10 (Part A) + 30 (Part B) + 30 (Part C).

Part A: Answer all of the following ten short questions

Problem 1 (10 points; each question 1 point)
Provide short answers and *brief* explanations where needed. No analysis is required. If you write more than a sentence or two, you are writing too much.

(a) Why is tensor consistency an important constraint on mathematical models of physical systems?

(b) What is Cauchy's stress theorem? What principles does it rely on?

(c) What is the physical principle expressed in the following equation, and which quantities require constitutive modeling?

$$\rho_0 \frac{\partial^2 \mathbf{u}}{\partial t^2} = \mathrm{Div}\mathbf{F}\mathbf{S} + \mathbf{f}_0$$

(d) What physical phenomenon is expressed in the following equation, what is it called,

$$\nabla \times \mathbf{B} = \mu_0 \boldsymbol{j} + \mu_0 \epsilon_0 \frac{\partial \mathbf{E}}{\partial t}$$

and what is a common device that relies on this phenomenon?

(e) An electromagnetic wave is propagating in the direction of the unit vector $\mathbf{e}$. What can you say about the orientation of the electric and magnetic fields associated with the wave?

(f) Two commuting operators admit the same set of eigenstates: true or false?

(g) The Fermi pressure is a consequence of the Pauli exclusion principle: true or false?

(h) Explain very briefly how the notion of temperature arises in the context of statistical mechanics.

(i) The notion of spin of a particle arises from the principles of special relativity: true or false?

(j) Explain very briefly why we can think of light as a collection of discrete energy quanta called photons.

Part B: Solve one and only one of the following two problems (2 or 3)

Problem 2 (30 points)
Consider a string of length L tensioned with a force F, with both ends motionless, as on a stringed instrument (this is Austin, so say a guitar). Assume that any string displacement is confined to a plane containing the string. Let x_1 be the coordinate in the direction of the string, and x_2 the coordinate in the direction in which the string is displaced. The fixed ends of the string are at $\mathbf{x} = (0, 0)$ and $(L, 0)$ Finally, let $w(x_1, t)$ be the displacement of the string in the x_2 direction from $x_2 = 0$, let ρ be the mass of the string per unit length, and let g be the acceleration of gravity which is directed in the negative x_2 direction.

(a) Let $\Omega = [a, b]$ be some interval in x_1. Write an expression of conservation of x_2-momentum in the interval Ω, assuming that the displacement is small so that changes in the tension of the string are negligible.

(b) Use the fact that the interval Ω is arbitrary to write a partial differential equation for w.

(c) What are the boundary conditions for the above PDE.

(d) What is the steady solution for w?

(e) If $g = 0$, what phenomenon does the equation from (b) describe.

(f) Again assuming $g = 0$, we seek solutions of the form $w(x_1, t) = \sin(\omega t)v(x_1)$. What are the possible values of ω (the eigenvalues) and what are the associated solutions $v(x_1)$ (eigenfunctions)?

(g) If I want to make a guitar string with a fundamental frequency (lowest vibrational frequency) that is lower (i.e. lower pitch), what properties of the string might I adjust, and how?

(h) This analysis was predicated on the assumption that the variations in the string tension are negligible. Suppose the string is vibrating at its fundamental frequency with amplitude A (i.e. the maximum displacement is A), the string diameter is d and the string material has Young's modulus E. Estimate the magnitude of the variations of string tension by assuming that each point on the string is displaced only in the x_2 direction. What condition must be satisfied for this variation to be negligible?

Problem 3

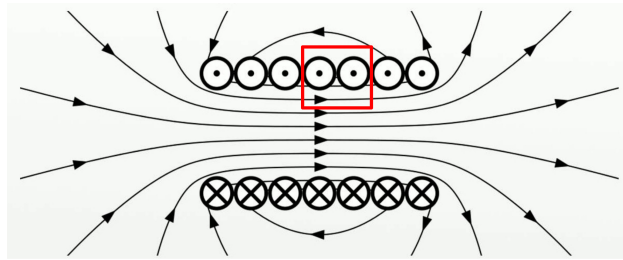

(30 points)
Consider a solenoid which consists of wire wrapped many times around a circular cylinder of length l and cross-sectional area A. There are N turns of wire per unit length. A current I flows through the wire creating a magnetic field as shown in the figure. Symmetry requires that away from the ends of the solenoid, the magnetic field in the interior is directed axially. Assuming that $l^2 \gg A$, the magnetic field is negligibly small outside of the solenoid. Under this assumption determine the following:

(a) Use the integral form of Ampere's law to show that away from the ends, the magnetic field B in the interior of the solenoid is independent of location and determine B. **Hint:** Consider a loop consisting of two short axial segments, one inside and one outside the solenoid, connected by two radial segments, as with the red loop shown in the figure.

(b) If the current changes, then the magnetic field in the solenoid must change. Use the integral form of Faraday's law and the result from (a) to determine the electromotive force (emf) in a single turn of the solenoid winding due to changing current (the fact that the winding turn does not exactly form a closed loop is negligible).

(c) Use the fact that the turns are connected serially to determine the total emf V in the solenoid. Note that we are implicitly assuming that the $\partial E/\partial t$ term in Ampere's law is negligible.

(d) The power required to drive a current I through an emf V is simply VI. Use the result of (b) to determine the total energy required to bring the current in the solenoid from 0 to I.

(e) This energy, which is recovered when the current is brought back to zero is considered to reside in the magnetic field in the solenoid. Use the above results to show that the energy per unit volume in a magnetic field B is given by $B^2/2\mu_0$.

(f) A similar analysis in a capacitor yields an energy density in an electric field given by $\epsilon_0 E^2/2$. Use Maxwell's equations to derive an evolution equation for the evolution of the energy density $e = \frac{1}{2}(\epsilon_0 E^2 + B^2/\mu_0)$ in an electromagnetic field, assuming that the current density is zero.

(g) What is the energy flux?

Part C: Solve one and only one of the following two problems (4 or 5)

<u>Problem 4</u> (30 points)
We consider a one-dimensional charged quantum harmonic oscillator subject to an external electric field. The Hamiltonian describing this oscillator is:

$$\hat{H} = -\frac{\hbar^2}{2m}\frac{\partial^2}{\partial x^2} + \frac{1}{2}m\omega^2 x^2 - qEx \ ,$$

where m, ω, q are the oscillator mass, frequency, and charge, respectively, and E is the applied electric field. We also define the creation and annihilation operators $\hat{a}^\dagger$ and $\hat{a}$ as usual:

$$\hat{a} = \sqrt{\frac{m\omega}{2\hbar}}\left(x + \frac{\hbar}{m\omega}\frac{\partial}{\partial x}\right) \ , \qquad \hat{a}^\dagger = \sqrt{\frac{m\omega}{2\hbar}}\left(x - \frac{\hbar}{m\omega}\frac{\partial}{\partial x}\right) \ .$$

(a) Show that the ladder operators defined above obey the commutation relation $[\hat{a}, \hat{a}^\dagger] = 1$.

(b) Using the above definitions of the creation and annihilation operators and the commutation relation determined in (a), show that the Hamiltonian can be written in the following equivalent form:

$$\hat{H} = \hbar\omega \left(\hat{a}^\dagger \hat{a} + \frac{1}{2} \right) - qE\sqrt{\frac{\hbar}{2m\omega}}(\hat{a} + \hat{a}^\dagger) \, .$$

(c) Verify that the ladder operators are dimensionless and that the Hamiltonian in the last equation has the correct units of energy.

(d) The Hamiltonian in (c) is called a "shifted" quantum harmonic oscillator, because it can be expressed as the Hamiltonian of a standard quantum harmonic oscillator (i.e. in the absence of electric field) by defining "shifted" creation/annihilation operators as follows:

$$\hat{b} \stackrel{\text{def}}{=} \hat{a} - \frac{qE}{\hbar\omega}\sqrt{\frac{\hbar}{2m\omega}} \, , \qquad \hat{b}^\dagger \stackrel{\text{def}}{=} \hat{a}^\dagger - \frac{qE}{\hbar\omega}\sqrt{\frac{\hbar}{2m\omega}} \, .$$

Using these definitions, show that the Hamiltonian obtained in (b) can also be written in the following equivalent form:

$$\hat{H} = \hbar\omega \left(\hat{b}^\dagger \hat{b} + \frac{1}{2} \right) - \frac{\hbar^2}{2m} \left(\frac{qE}{\hbar\omega} \right)^2 \, .$$

(e) Let us call $|0\rangle$ the normalized lowest-energy eigenstate (ground state) of the Hamiltonian in the last equation. Show that the energy eigenvalue ε_0 of this state is bounded as follows:

$$\varepsilon_0 \geq \frac{\hbar\omega}{2} - \frac{\hbar^2}{2m} \left(\frac{qE}{\hbar\omega} \right)^2 \, .$$

(f) It can be proven that the ground state eigenvalue ε_0 coincides precisely with the lower bound given in (e). Sketch the dependence of the ground state eigenvalue on the electric field E.

(g) To better understand the dependence of ε_0 on E sketched in (f), sketch the potential energy of the oscillator as a function of x for the following three cases:

$$\text{i)} \quad E = 0, \qquad \text{ii)} \quad E = \frac{1}{q}\sqrt{\frac{2m\omega}{\hbar}}\hbar\omega, \qquad \text{iii)} \quad E = -\frac{1}{q}\sqrt{\frac{2m\omega}{\hbar}}\hbar\omega \, .$$

In your plot use dimensionless units by showing the potential divided by $\hbar\omega$ and the position divided by $\sqrt{\hbar/(2m\omega)}$.

(h) Using the plot in (g), explain why the energy of the ground state decreases upon application of an electric field, and sketch the ground state wavefunction in each of the three cases considerd in (g).

<u>Problem 5</u> (30 points)

In a paramagnetic crystal, each atom carries a spin that can be oriented parallel or antiparallel to an applied magnetic field. The energy of the parallel and antiparallel configurations are $E_1 = -\mu_\mathrm{B} B$ and $E_2 = +\mu_\mathrm{B} B$, respectively, where μ_B is the Bohr magneton and B is the magnetic field. Spins belonging to different atoms do not interact.

(a) Write the canonical partition function Z of this system.

(b) Starting from the definition of partition function in the canonical ensemble, show that the canonical average of the energy of one spin in thermodynamic equilibrium is given by:

$$\langle E \rangle = -\frac{\partial}{\partial \beta} \log Z, \qquad \beta = \frac{1}{k_{\mathrm{B}} T} ,$$

where T is the absolute temperature and k_{B} is Boltzmann's constant.

(c) Using the results of (a) and (b), express the average energy of one spin in the canonical ensamble as a function of temperature and magnetic field.

(d) Sketch the dependence of the average energy obtained in (c) on the absolute temperature, for temperatures between 0 and 10 K, corresponding to an applied magnetic field $B = 1$ T. Express the energy in meV, and indicate units and scales in your plot.

(e) Express the heat capacity per spin as a function of the absolute temperature T and the magnetic field B.

(f) Sketch the dependence of the heat capacity per spin on temperature, for temperatures between 0 and 10 K and for a magnetic field $B = 1$ T. Express the heat capacity as a ratio to the Boltzmann constant and indicate units and scales in your plot.

(g) Explain why the heat capacity of this system vanishes (i) at very low temperature and (ii) at very high temperature.

(h) In (a)-(g) we considered a paramagnet with two energy levels per atom. Now imagine a different system with three energy levels per atom, say $E_1 < E_2 < E_3$. Sketch the heat capacity of this three-level system as a function of temperature, and motivate your answer.

Cheat sheet

$S_{11} = E \dfrac{\partial u_1}{\partial X_1}$ for uniaxial loading

$$\epsilon_0 \nabla \cdot \mathbf{E} = \rho \qquad \int_{\partial\Omega} \epsilon_0 \mathbf{E} \cdot \mathbf{n} \, dA = \int_{\Omega} \rho \, d\mathbf{x}$$

$$\nabla \cdot \mathbf{B} = 0 \qquad \int_{\partial\Omega} \mathbf{B} \cdot \mathbf{n} \, dA = 0$$

$$\nabla \times \mathbf{B} = \mu_0 \boldsymbol{j} + \mu_0 \epsilon_0 \frac{\partial \mathbf{E}}{\partial t} \qquad \oint \mathbf{B} \cdot d\mathbf{x} = \int \left(\mu_0 \boldsymbol{j} + \mu_0 \epsilon_0 \frac{\partial \mathbf{E}}{\partial t} \right) \cdot \mathbf{n} \, dA$$

$$\nabla \times \mathbf{E} = -\frac{\partial \mathbf{B}}{\partial t} \qquad \oint \mathbf{E} \cdot d\mathbf{x} = -\int \frac{\partial \mathbf{B}}{\partial t} \cdot \mathbf{n} \, dA$$

Bohr magneton: $\mu_{\mathrm{B}} = 0.058$ meV/T

Boltzmann constant: $k_{\mathrm{B}} = 0.086$ meV/K

Heat capacity: $C_V = d\langle E \rangle / dT$

EXAM # ___

CSEM Area C Preliminary Exam
The University of Texas at Austin
May 10, 2023

The exam consists of three parts, Part A (short questions), Part B (questions about topics covered during the first semester), and Part C (questions about topics covered during the second semester).

You are required to answer all questions in Parts A, B, and C. The total numbers of points is 10 (Part A) + 30 (Part B) + 30 (Part C).

Part A: Answer the following short questions

Problem 1 (10 points)
Provide short answers and *brief* explanations where needed. No analysis is required.

1. (1pt) What is the difference between enthalpy and Helmholtz free energy?
2. (1pt) Based on what principle can we determine that the Cauchy stress tensor is symmetric?
3. (1pt) Explain in one sentence the physical meaning of stress power.
4. (1pt) Why do we rather work with the second – as opposed to the first – Piola-Krichhoff tensor?
5. (1pt) How are non-Newtonian fluids distinguished from Newtonian fluids?
6. (1pt) If two operators admit the same set of eigenstates, then these operators commute: true or false?
7. (1pt) Describe in one sentence the difference between microcanonical and canonical ensembles.
8. (1pt) What physics does the Dirac equation describe that is not captured by the Schrödinger equation?
9. (1pt) Explain in one sentence how the notion of photons emerges from Maxwell's equations.
10. (1pt) State, in one sentence, the principle of equipartition of energy for an ideal classical gas.

Part B: Solve the following two problems

Problem 2 (15 points)
Consider the deformation $\boldsymbol{x} = \boldsymbol{\varphi}(\boldsymbol{\xi}, t)$ given by

$$\begin{aligned} x_1 &= (1 + \beta t^2)\, \xi_1 \\ x_2 &= \sin(\omega t)\, \xi_2 + \cos(\omega t)\, \xi_3 \\ x_3 &= \cos(\omega t)\, \xi_2 - \sin(\omega t)\, \xi_3 \end{aligned} \tag{1}$$

(a) (3 pts) Find the components of the inverse motion $\boldsymbol{\xi} = \boldsymbol{\varphi}^{-1}(\boldsymbol{x}, t)$.

(b) (3 pts) Find the components of the spatial velocity field $\boldsymbol{v}(\boldsymbol{x}, t)$.

(c) (6 pts) Find the components of the rate of strain tensor (D) and spin tensor (W). Verify that D is determined by β, whereas W is determined by ω.

(d) (3 pts) Compute the relation between two volume elements in the material and the spatial coordinates.

Problem 3 (15 points)
A thermo-elastic constitutive relation for the Helmholtz free energy is given by $\Psi = \Psi(\mathbf{E}, \theta, \nabla\theta)$ where $\mathbf{E}$ is the Green-St. Venant strain tensor and θ is the absolute temperature.

1. (10 pts) Show that the Coleman-Noll method results in Ψ being independent of $\nabla\theta$.
2. (5 pts) After the simplification from (a), show that this constitutive relation for Ψ satisfies the material frame indifference principle.

Part C: Solve the following two problems

Problem 4 (15 points)
We consider the following Hamiltonian:

$$\hat{H} = \varepsilon(\hat{a}^\dagger \hat{a} + \hat{a}^\dagger \hat{a} \hat{a}^\dagger \hat{a})$$

where ε is a real-valued positive constant with units of an energy, and the dimensionless operators $\hat{a}^\dagger$ and $\hat{a}$ are defined by the following operations on a complete orthonormal basis set $|n\rangle$ with $n = 0, 1, 2, \cdots$:

$$\hat{a}^\dagger |n\rangle = \sqrt{n+1}|n+1\rangle, \qquad \hat{a}|n\rangle = \sqrt{n}|n-1\rangle \tag{2}$$

(a) (4pts) Starting from Eq. (2), derive the commutation relation between $\hat{a}$ and $\hat{a}^\dagger$.

(b) (4pts) Evaluate the matrix elements of $\hat{H}$ in the basis of states $|n\rangle$, and determine its eigenstates and eigenvalues.

(c) (5pts) We consider the state:

$$\frac{1}{\sqrt{2}}|0\rangle + \frac{1}{\sqrt{2}}|1\rangle$$

Evaluate the expectation value and the uncertainty of the Hamiltonian $\hat{H}$ on this state.

(d) (2pts) Is the state considered in (c) a stationary state? Motivate your answer.

Problem 5 (15 points)
We consider a set of non-interacting classical particles of mass m, confined in a cubic box of volume $(2a)^3$ by the following potential:

$$V(x,y,z) = \begin{cases} V_0 & \text{if } |x| < a \text{ and } |y| < a \text{ and } |z| < a \\ +\infty & \text{otherwise} \end{cases}$$

with V_0 a real-valued positive constant.

(a) (2pts) Write the classical Hamiltonian of each particle.

(b) (5pts) Show that the canonical partition function of this system of particles is of the form

$$Z = A\,T^{3/2}\exp(-B/T)$$

with A and B being real-valued positive constants. Determine the constants A and B.

(c) (4pts) Using the Gibbs distribution, determine the probability function $p(x,y,z)$ of finding a particle at the point with coordinats x, y, z.

(d) (4pts) Evaluate the probability of finding a particle (i) within the box and (ii) outside the box. For this exercise, you can either use the result of (c), or you can use intuitive arguments.

CSEM Area C Preliminary Exam
The University of Texas at Austin
May 15, 2024

The exam consists of three parts, Part A (short questions), Part B (long questions on topics covered during the first semester), and Part C (long questions on topics covered during the second semester). You may have 4 sheets of 8.5×11in paper with you during the exam (cheet sheets). Please hand in your note sheets with your exam.

Part A: Answer all of the following ten short questions

Problem 1 (20 points; each question 2 point)
Provide short answers and *brief* explanations where needed. No analysis is required. If you write more than a sentence or two, you are writing too much.

(a) What is a (second rank) tensor?

(b) When the conservation of linear momentum in a continuum is expressed using the Eulerian description, one of the terms is $\mathrm{div}\mathbf{T}$, where $\mathbf{T}$ is the Cauchy stress tensor. What does this term represent?

(c) What is material frame indifference, and why is it important?

(d) What physical phenomenon is expressed in the following equation, what is it called,

$$\nabla \times \mathbf{E} = -\frac{\partial \mathbf{B}}{\partial t}$$

and what is a common device that relies on this phenomenon?

(e) A particle with charge q is located at point $\mathbf{x}$ and is traveling with velocity $\mathbf{v}$ in an electric field $\mathbf{E}$ and magnetic field $\mathbf{B}$. What is the force on the particle?

(f) What is Hamilton's principle and what is its use in statistical mechanics?

(g) What is tunneling and when do you observe it?

(h) What is Ehrenfest theorem and why is it useful?

(i) What is the importance of Hermitian operators in quantum mechanics?

(j) Explain how you would use the Virial theorem to estimate the average potential energy of a system of N-independent harmonic oscillators in 3D?

Part B: Solve both of the following two problems (2 and 3)

Problem 2 (20 points)
The incompressible Navier-Stokes equations for a fluid in a uniform gravitational field with acceleration vector $\mathbf{g}$ can be written in several different forms, two of them are:

$$\frac{\partial \mathbf{v}}{\partial t} + (\mathbf{v} \cdot \text{grad}\,)\,\mathbf{v} = -\frac{1}{\rho}\text{grad}\ p + \nu\Delta\mathbf{v} + \mathbf{g} \tag{1}$$

$$\frac{\partial \mathbf{v}}{\partial t} - \mathbf{v} \times \boldsymbol{\omega} = -\frac{1}{\rho}\text{grad}\ p - \frac{1}{2}\text{grad}\ |\mathbf{v}|^2 + \nu\Delta\mathbf{v} + \mathbf{g} \tag{2}$$

where $\boldsymbol{\omega} = \text{curl}\,\mathbf{v}$ is the vorticity, ν is the kinematic viscosity and Δ is the Laplacian operator.

(a) Show that these two forms of incompressible Navier-Stokes are in fact equivalent (**Hint:** You might find this easiest in index notation, and you can simply state and use tensor or vector calculus theorems that might be useful).

(b)

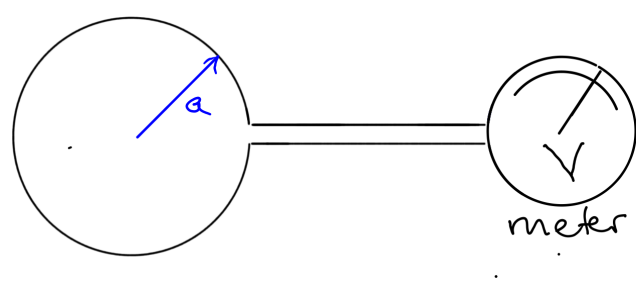

One way to write Bernoulli's equation (the most famous equation in fluid mechanics) is:

$$\mathbf{e} \cdot \text{grad}\ \left(p + \frac{1}{2}\rho|\mathbf{v}|^2 - \rho\mathbf{x} \cdot \mathbf{g}\right) = 0$$

where $\mathbf{e}$ is some unit vector. However, this is not true in general. There are several different sets of conditions under which Bernoulli's equation is true. Determine two such sets from the Navier-Stokes equations. You may use the equivalent forms of the Navier-Stokes equations listed above.

Problem 3 (20 points) You are interested in measuring the time varying magnetic field $\mathbf{B}(\mathbf{x}, t)$ at a point $\mathbf{x}$. It is proposed that a planar circular loop of wire of radius a as shown in the above figure be used as a probe. We will use Farady's law to analyze how that might work.

(a) Let $\mathbf{n}$ be a unit normal to the plane of the wire loop and assume that a is small enough that variations in $\mathbf{B}$ over the interior of the loop are negligible. If the center of the loop is placed at the point $\mathbf{x}$, what is the energy per unit charge gained/lost when the charge moves around the loop once? Does it matter how fast the charge is moving?

(b) Two leads (wires), which are so close together the magnetic field has negligible effect on them, connect the loop to a voltmeter as shown in the figure, to measure the voltage (or electromotive force) across the loop. What will the meter read? What will the measurement tell you about the magnetic field?

(c) To make the probe more sensitive, one might use several (N) loops of wire stacked on top of each other, with the same radius and connected in series, instead of one loop. What will the measured voltage be in this case?

Part C: Solve both of the following two problems (4 and 5)

Problem 4 (20 points)
A particle of mass m is in an infinitely deep potential well given by:

$$V(x) = \begin{cases} 0 & |x| \leq a \\ \infty & |x| > a \end{cases}$$

(a) What is the time-independent Schrödinger equation for this problem? (5 points)

(b) Find the wave function (normalized) for the ground, first, and second excited wave functions for this problem. (10 points)

(c) Find the energies of the ground state and the first and second excited states. (5 points)

Problem 5 (20 points)
For each of the questions below, provide all the relevant calculations and mathematical details to arrive at your answer.

(a) What is Liouville's theorem? Does Liouville's theorem hold for the motion of a damped pendulum? Explain with details. (5 points)

(b) Suppose the entropy of an ensemble is given by $S = -k_B \sum_i p_i \ \ln(p_i)$, where k_B is the Boltzmann constant and p_i is the probability of a microstate. Under what conditions does this entropy reduce to the Boltzmann entropy? (5 points)

(c) Suppose the partition function for a system in a canonical ensemble is given by $Q = 1 + \exp(-\beta\epsilon)$, where $\beta = \frac{1}{k_B T}$ and ϵ is the energy. What is the specific heat at constant volume for this system? (5 points)

(d) Why does the energy of a canonical ensemble approach that of a microcanonical ensemble when $N \to \infty$? (5 points)